積み木を真上から見る問題

左の積み木を真上から見たらどのような形に見えますか？
正しい見え方に○、別の見え方には×を書きましょう。

1

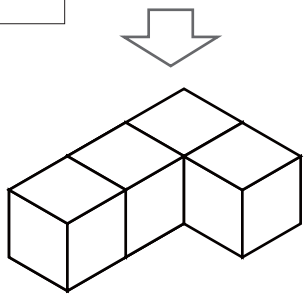

(　　)　(　　)　(　　)

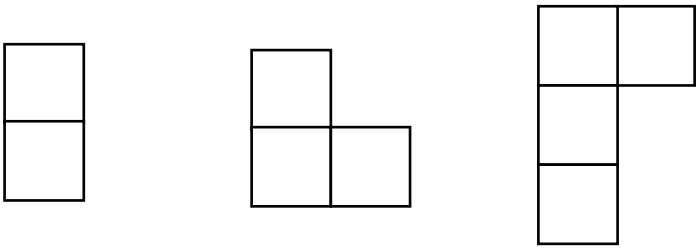

2

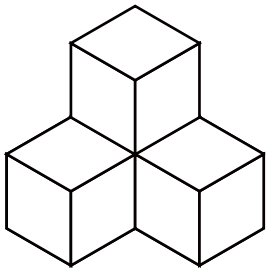

(　　)　(　　)　(　　)

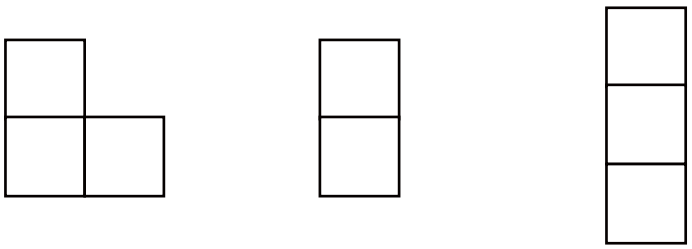

3

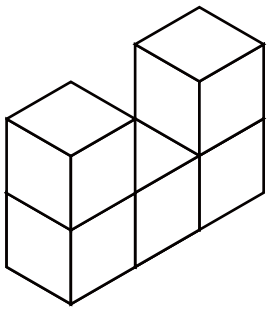

(　　)　(　　)　(　　)

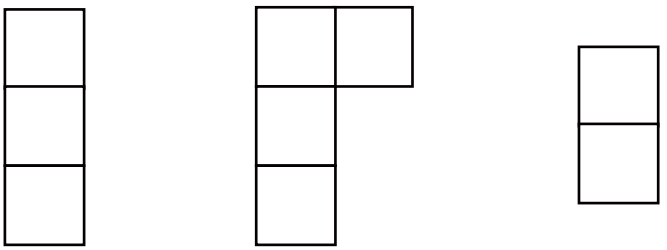

積み木を真上から見る問題

左の積み木を真上から見たらどのような形に見えますか？
正しい見え方に○、別の見え方には×を書きましょう。

1

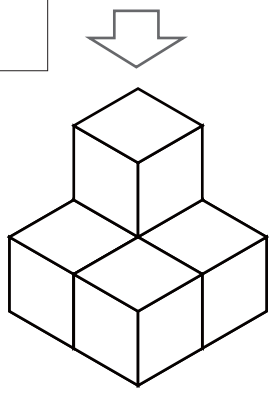

（　　）　（　　）　（　　）

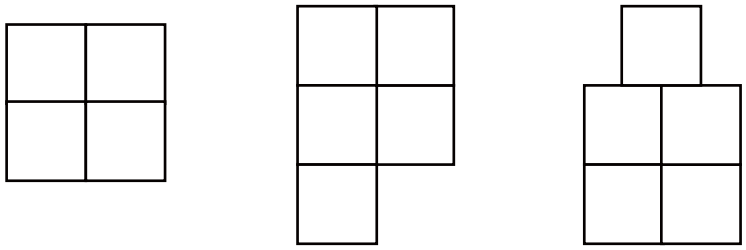

2

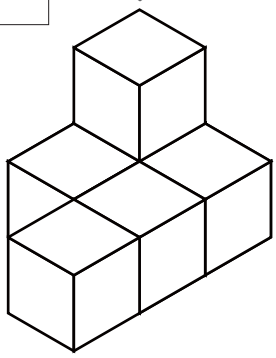

（　　）　（　　）　（　　）

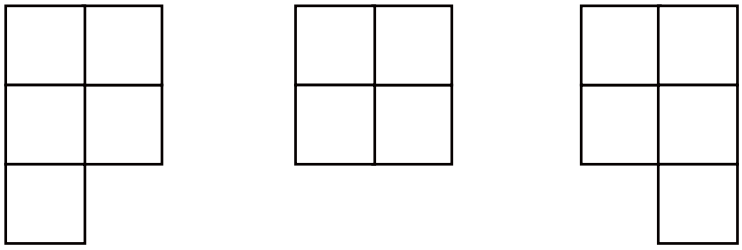

3

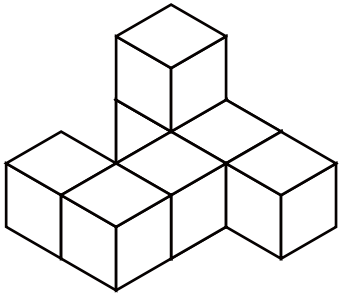

（　　）　（　　）　（　　）

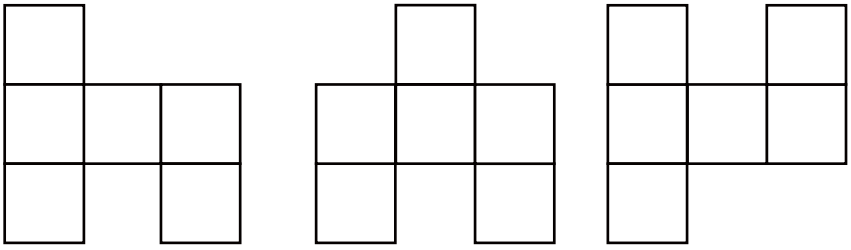

積み木を真上から見る問題

左の積み木を真上から見たらどのような形に見えますか？
正しい見え方に○、別の見え方には×を書きましょう。

1

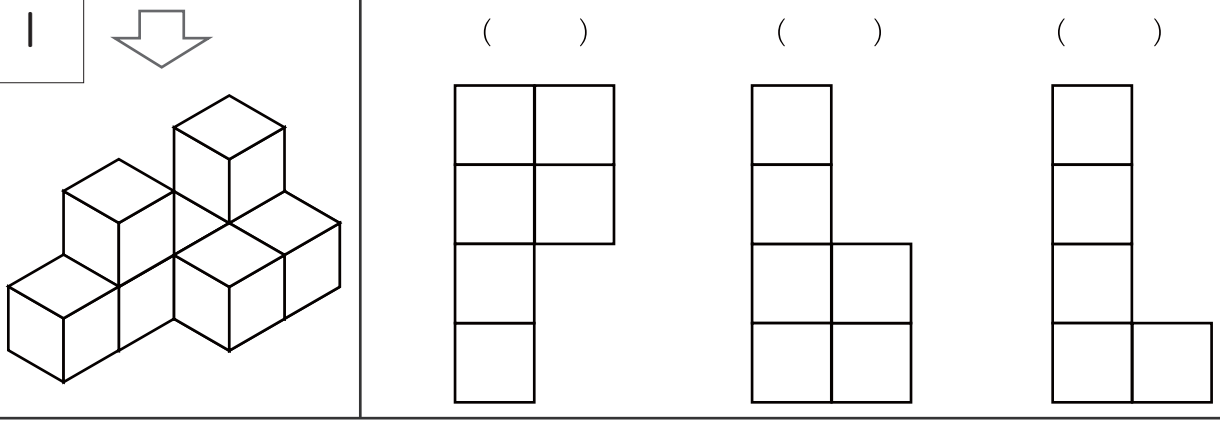

2

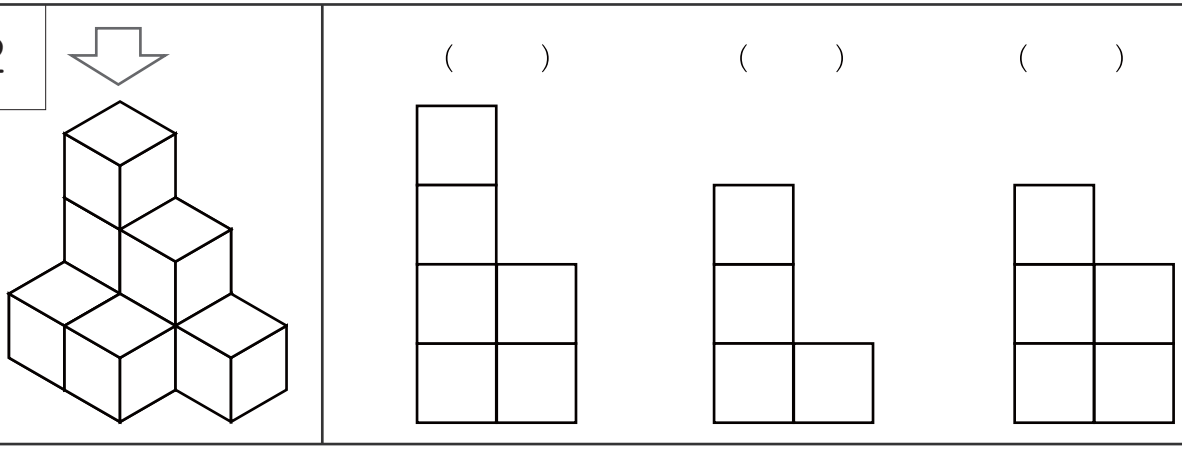

3

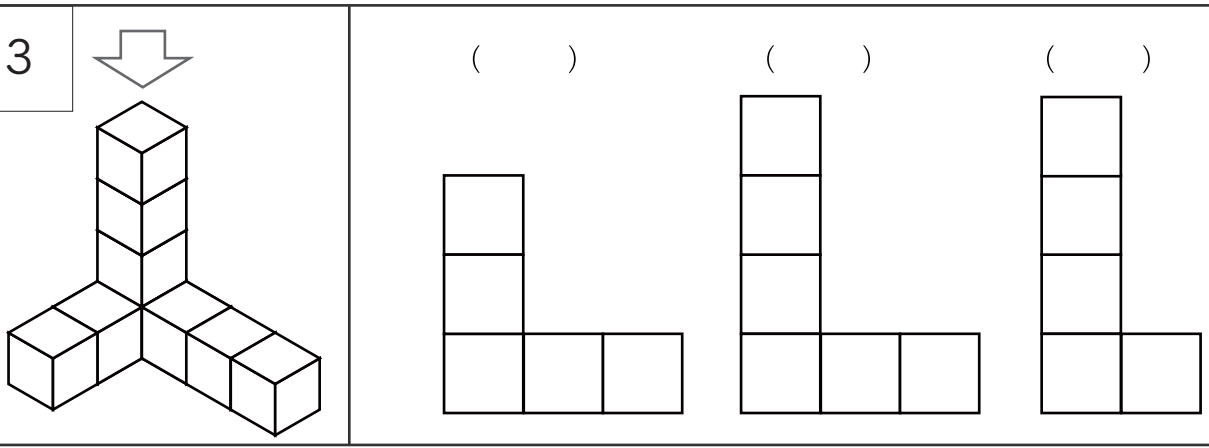

積み木を真上から見る問題

左の積み木を真上から見たらどのような形に見えますか？
正しい見え方に○、別の見え方には×を書きましょう。

1

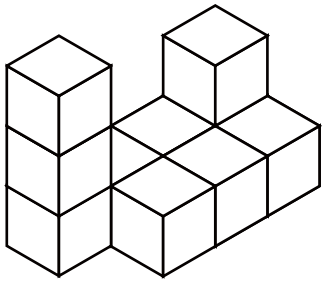

（　　）　（　　）　（　　）

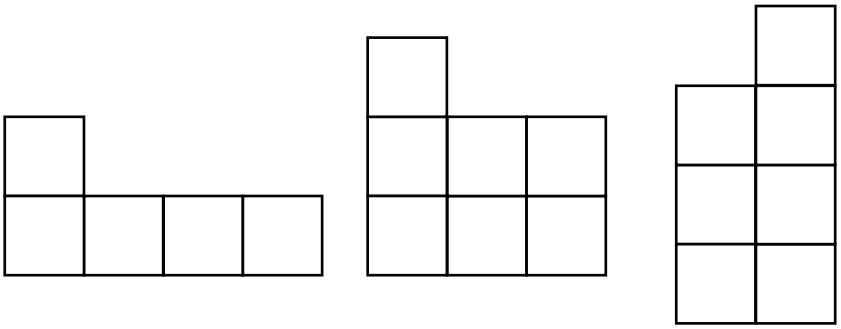

2

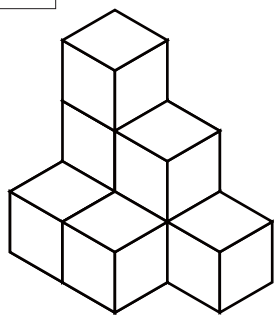

（　　）　（　　）　（　　）

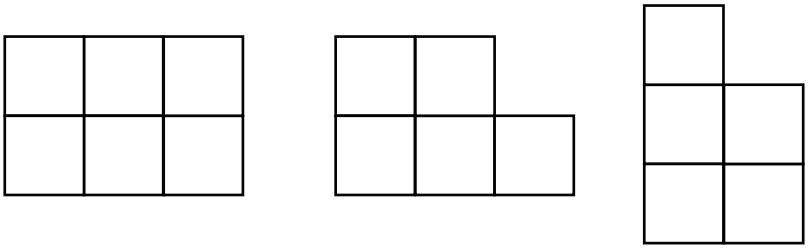

3

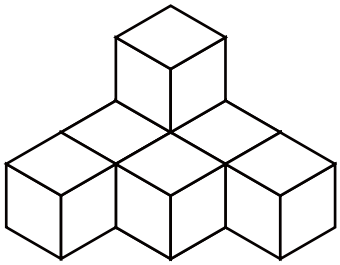

（　　）　（　　）　（　　）

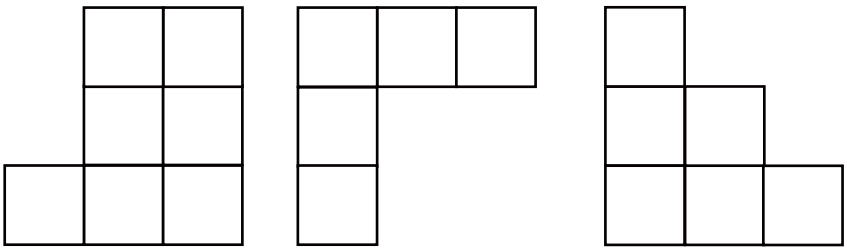